Can you give the bear 1 counter?

1

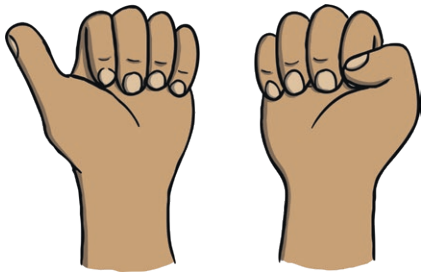

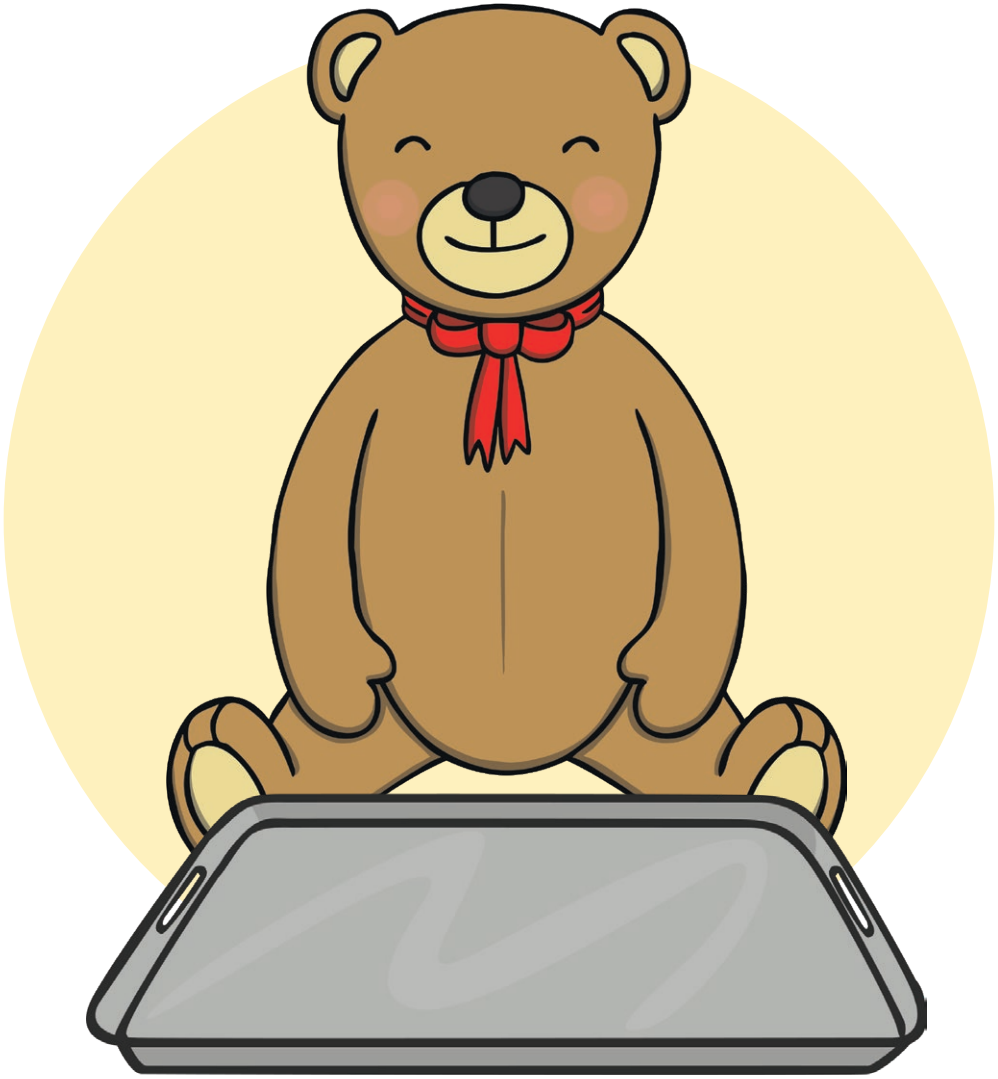

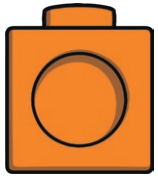

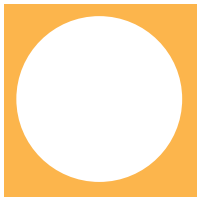

twinkl.com

Can you give the bear 2 counters?

2

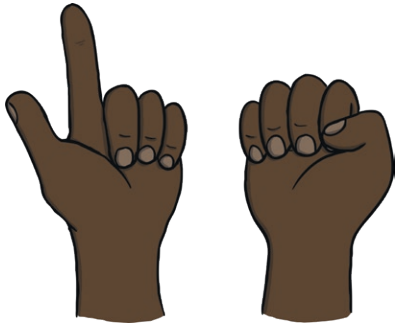

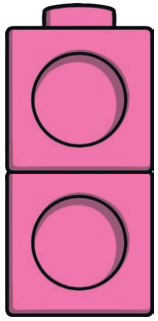

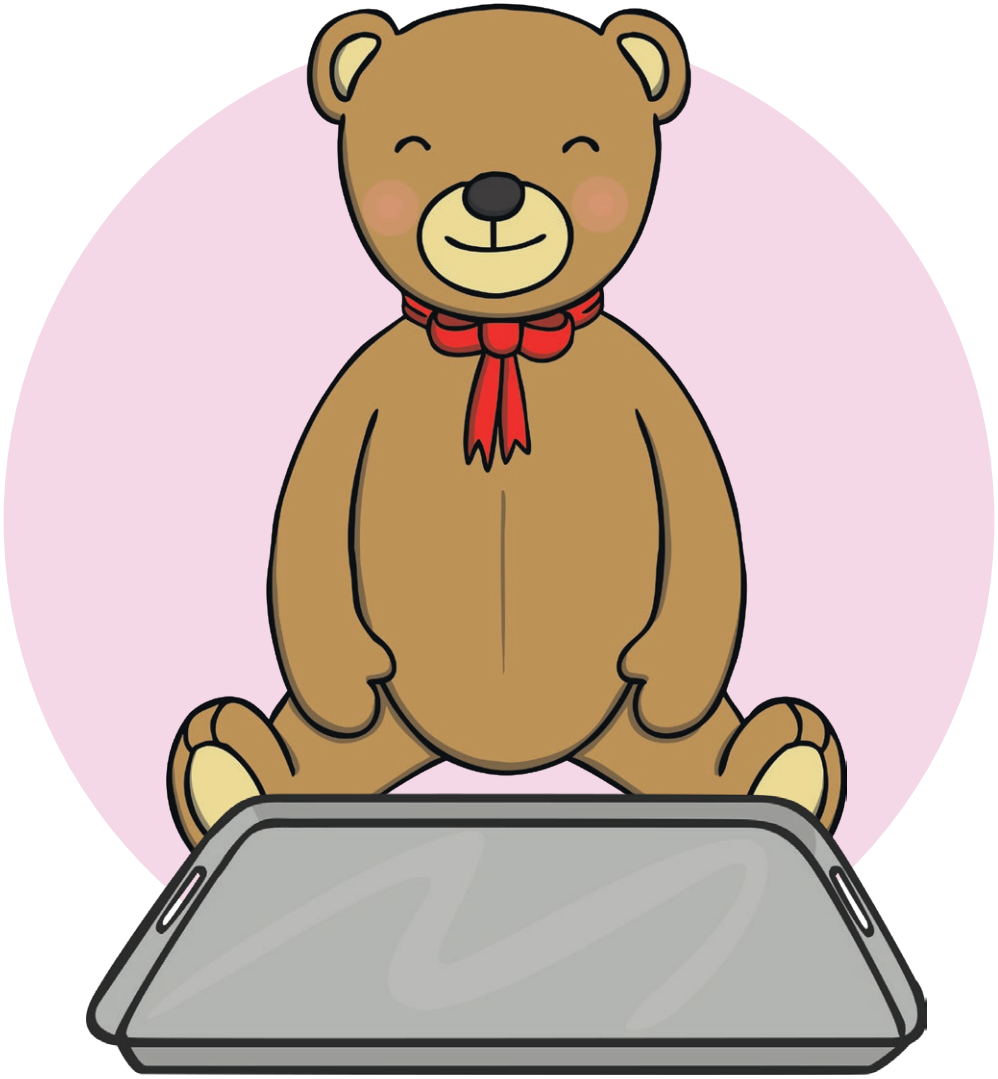

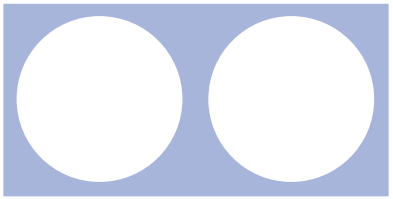

twinkl.com

Can you give the bear 3 counters?

3

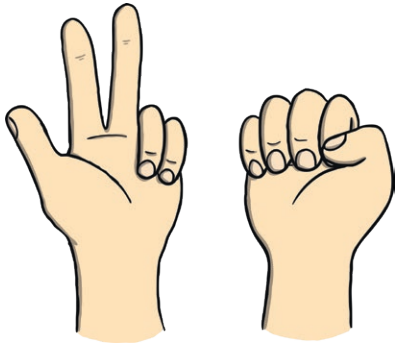

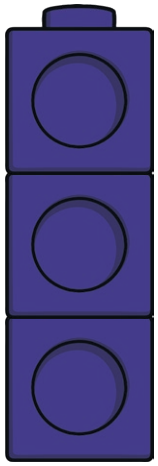

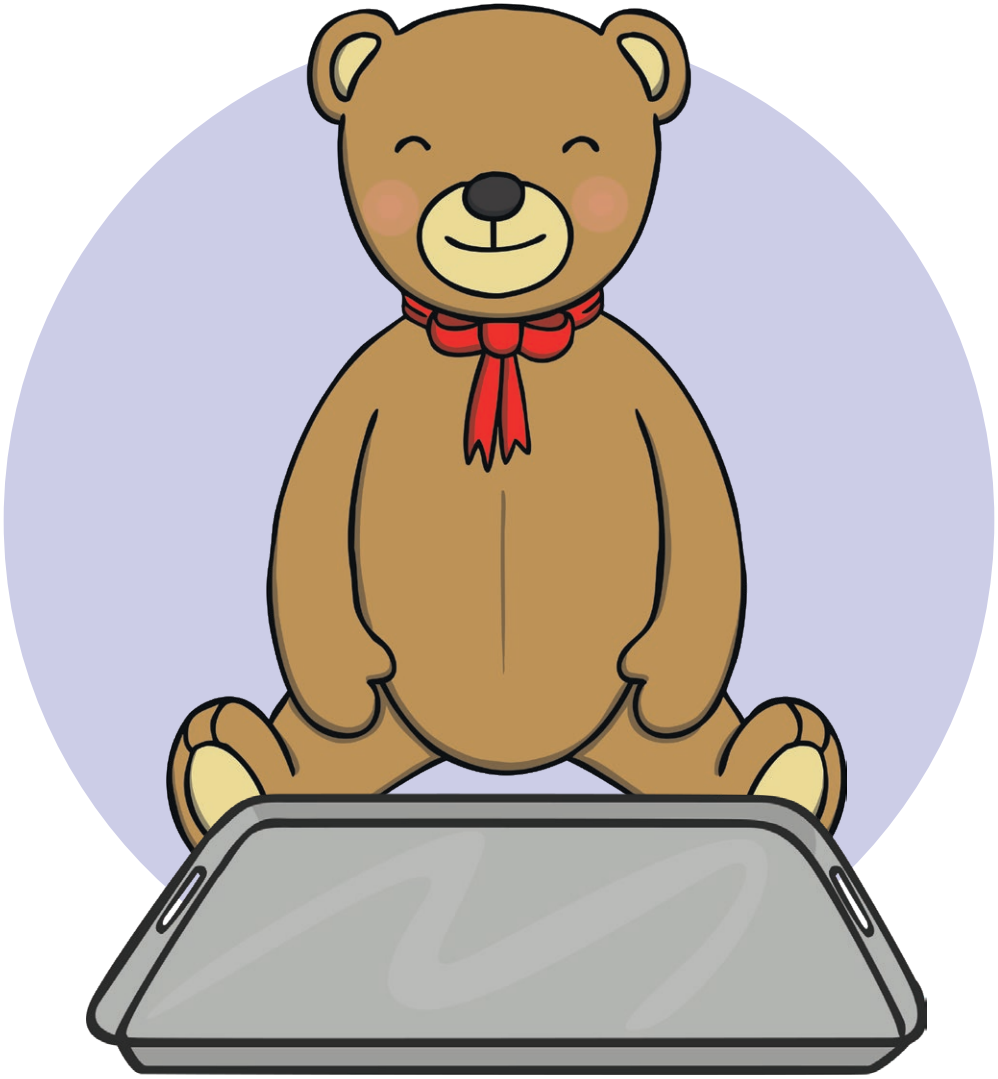

twinkl.com

Can you give the bear 4 counters?

4

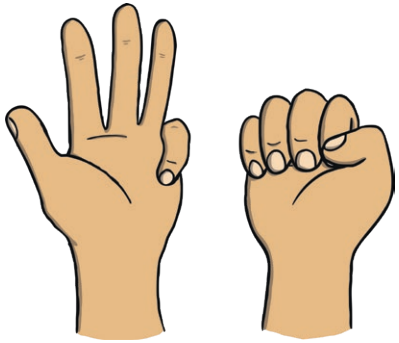

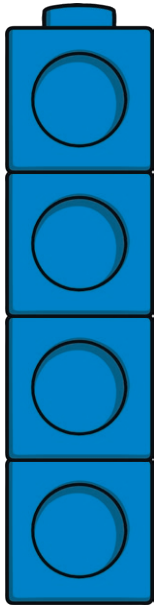

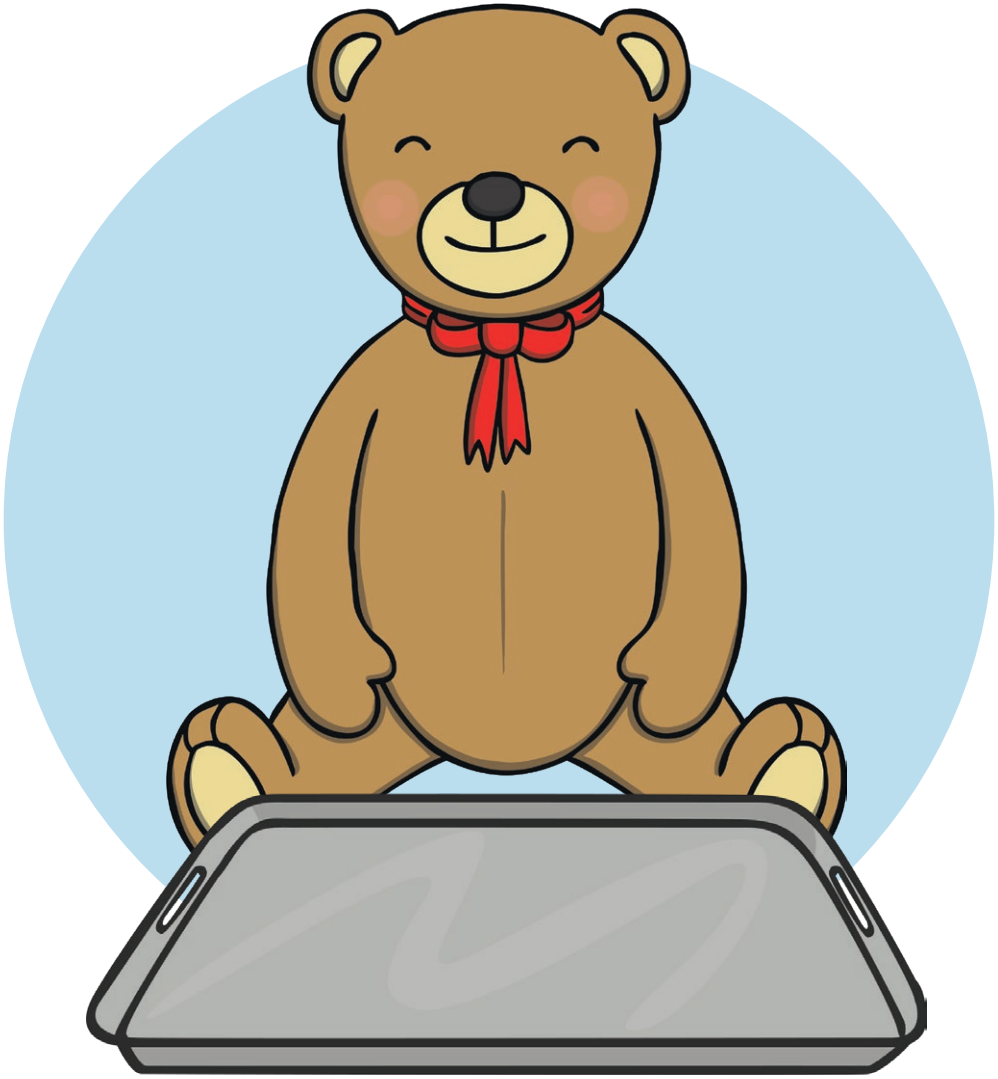

twinkl.com

Can you give the bear 5 counters?

5

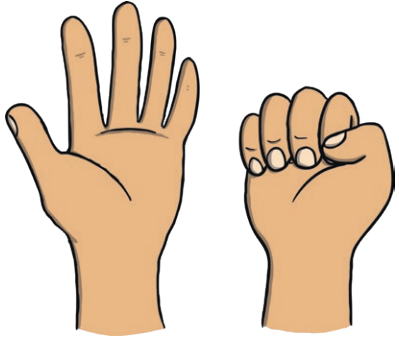

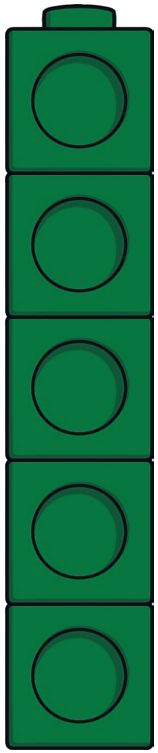

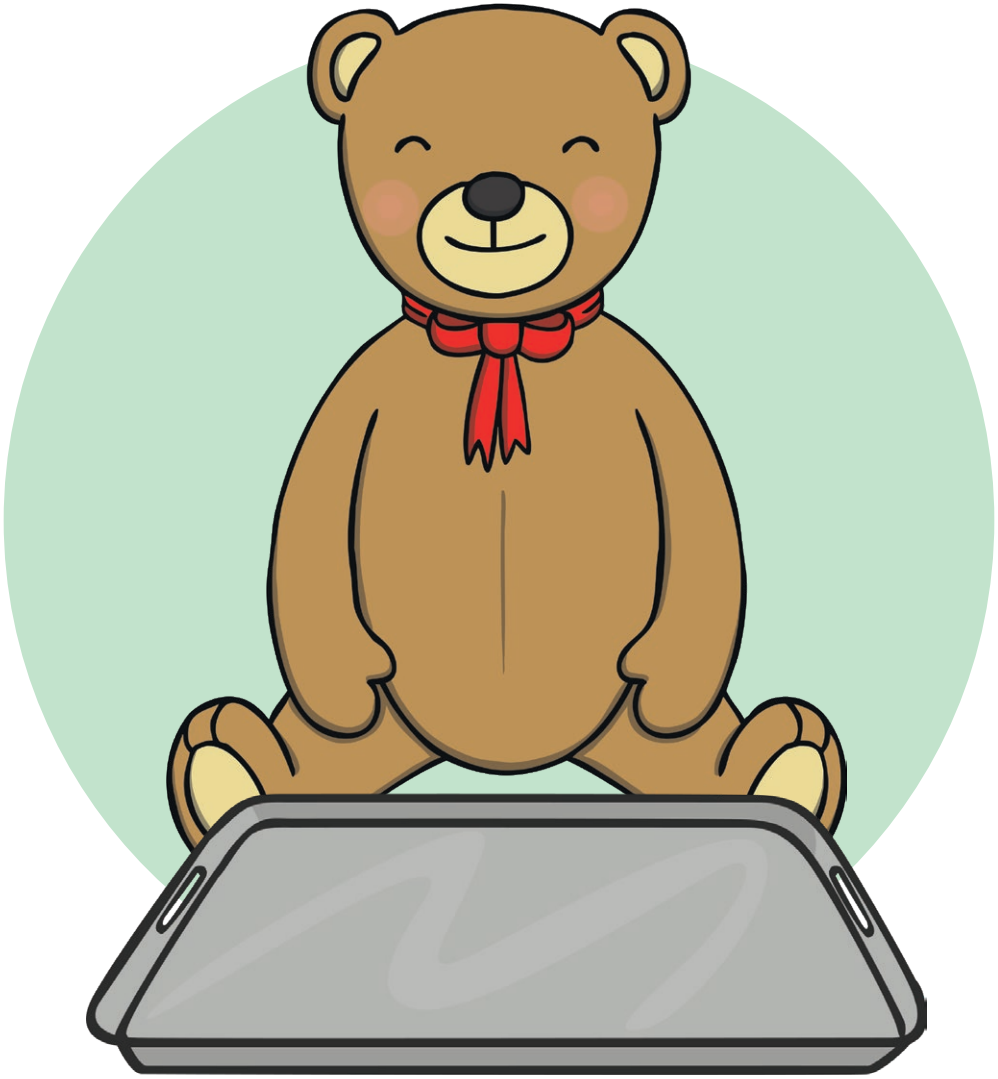

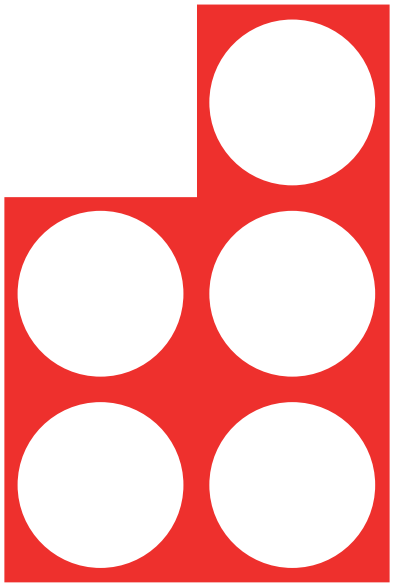

twinkl.com